My Piggy Bank

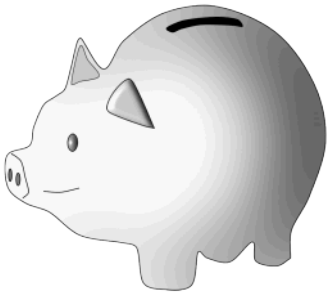

I opened my piggy bank and this is what I found inside...

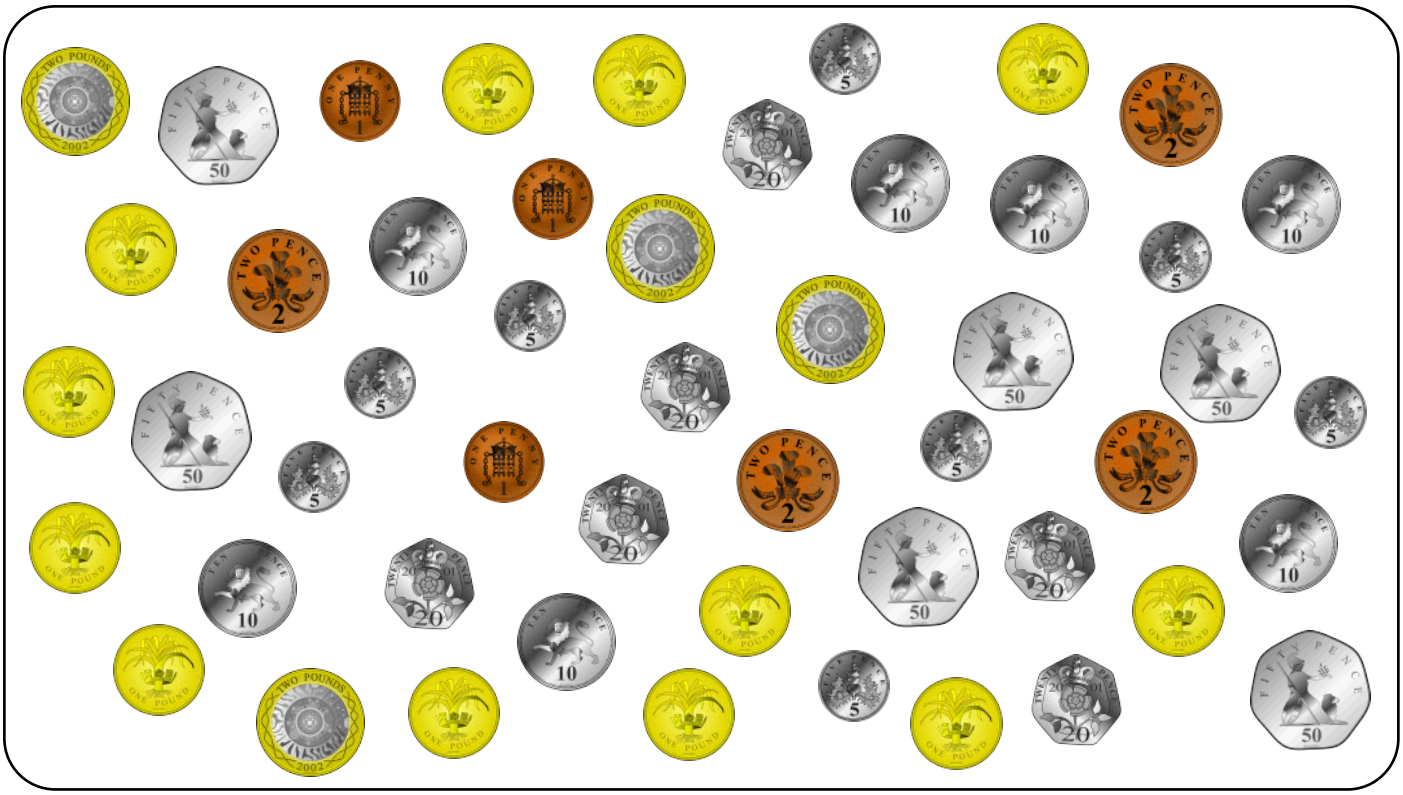

Complete a frequency table for the coins in my piggy bank.

Coin	Frequency
1p	3
2p	
5p	
10p	
20p	
50p	
£1	
£2	

SparkleBox © Copyright 2008, SparkleBox Teacher Resources (SpakleBox KS2 - www.sparklebox2.co.uk)

My Piggy Bank

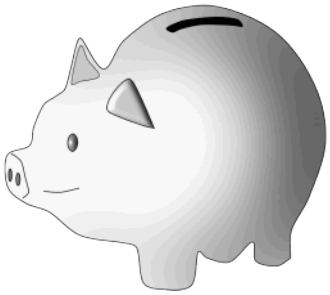

I opened my piggy bank and this is what I found inside...

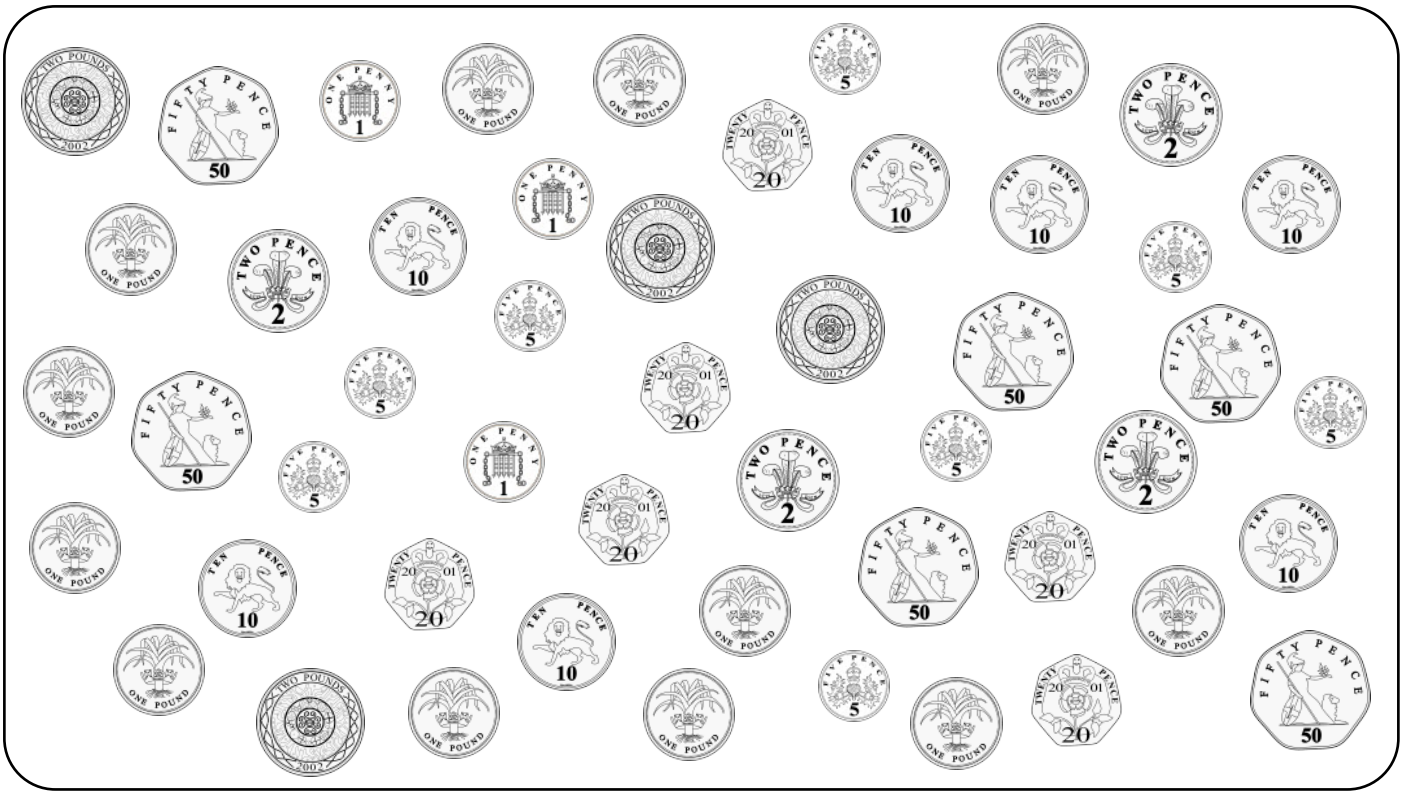

Complete a frequency table for the coins in my piggy bank.

Coin	Frequency
1p	3
2p	
5p	
10p	
20p	
50p	
£1	
£2	

SparkleBox © Copyright 2008, SparkleBox Teacher Resources (SpakleBox KS2 - www.sparklebox2.co.uk)

My Piggy Bank

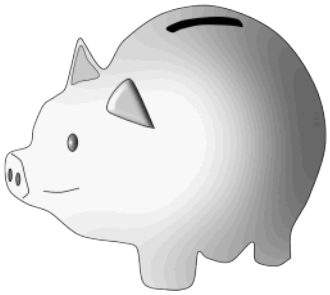

Answer these questions about the results.

1) Which of the coins is most common?

2) Which of the coins is the least common?

3) How many more £1 coins than 50p pieces?

4) How many copper coins are there?

5) How many silver coins are there?

6) How many coins altogether?

7) Which coins appeared less than 5 times?

8) Which coins appeared more than 10 times?

9) From your reading book choose a page and make a frequency table to show the numbers of letters that appear in each word.

Length of word	Frequency
1	
2	

SparkleBox © Copyright 2008, SparkleBox Teacher Resources (SpakleBox KS2 - www.sparklebox2.co.uk)